Mes.6 : Je sais lire l'heure

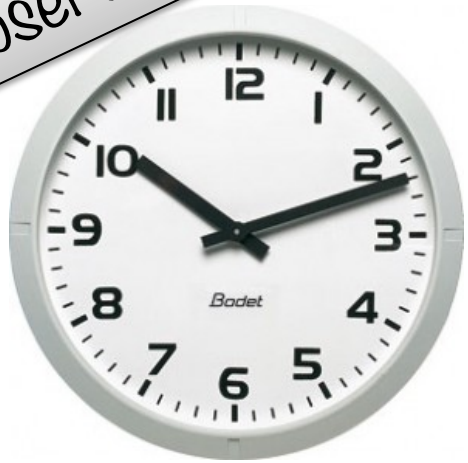

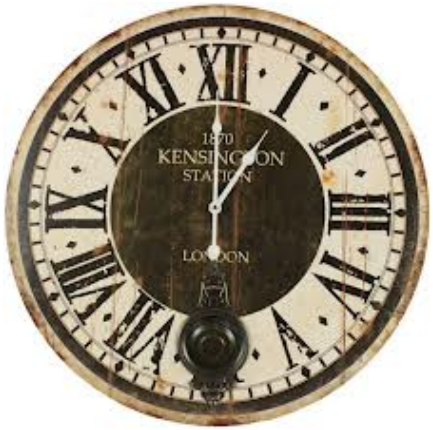

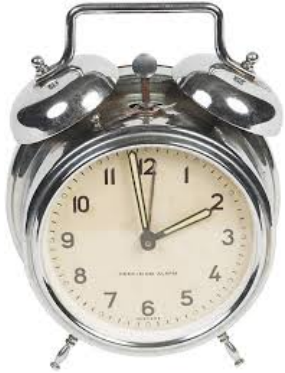

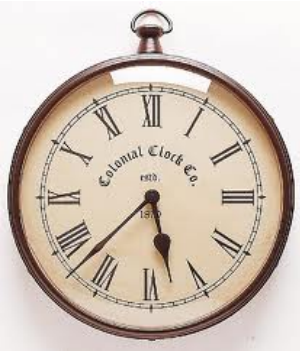

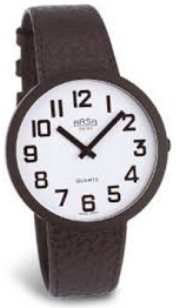

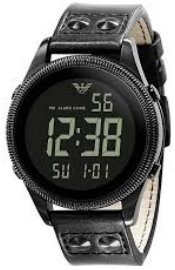

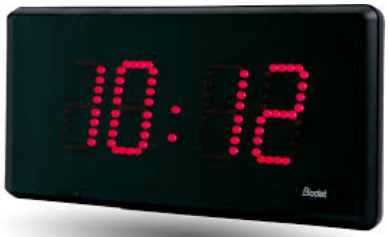

Observer

Le cartable de Séverine

Mes.6 : Je sais lire l'heure

Retenir

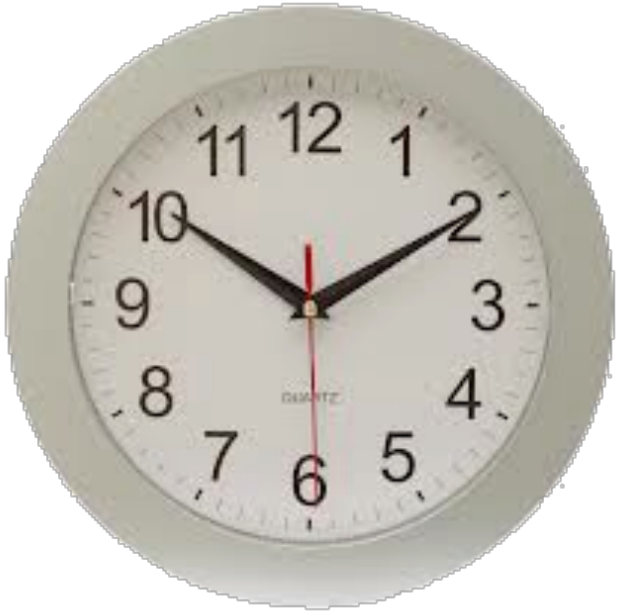

Sur cette horloge, on peut voir 3 aiguilles :

*la petite : elle indique les heures

*la grande : elle indique les minutes

*la fine rouge (la trotteuse) : elle indique les secondes.

Il faut 60 minutes pour faire une heure.

Quand la grande aiguille fait un tour, la petite avance d'une heure.

Le cartable de Séverine

Mes.6 : Je sais lire l'heure

Retenir

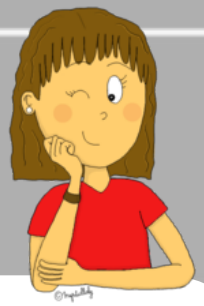

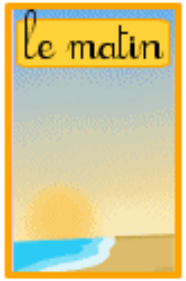

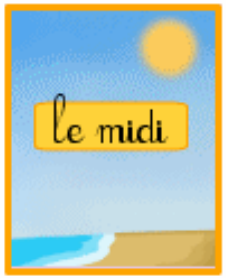

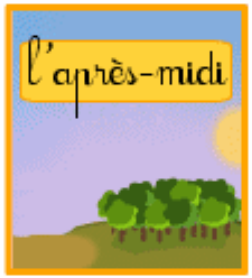

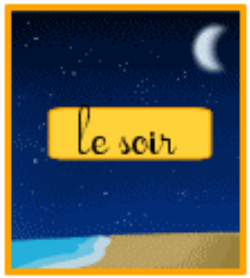

1 JOUR = 24 HEURES

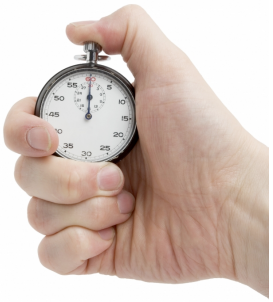

1 MINUTE = 60 SECONDES

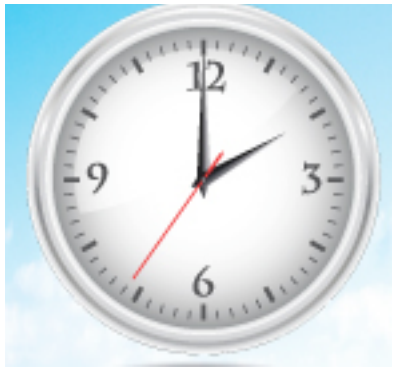

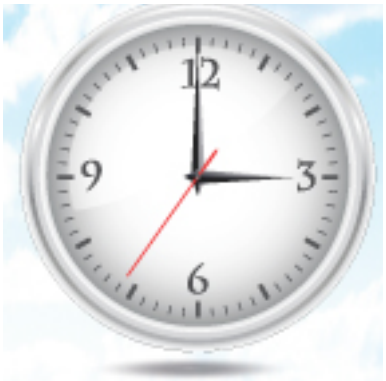

1 HEURE = 60 MINUTES

Le cartable de Séverine

Mes.6 : Je sais lire l'heure

Retenir

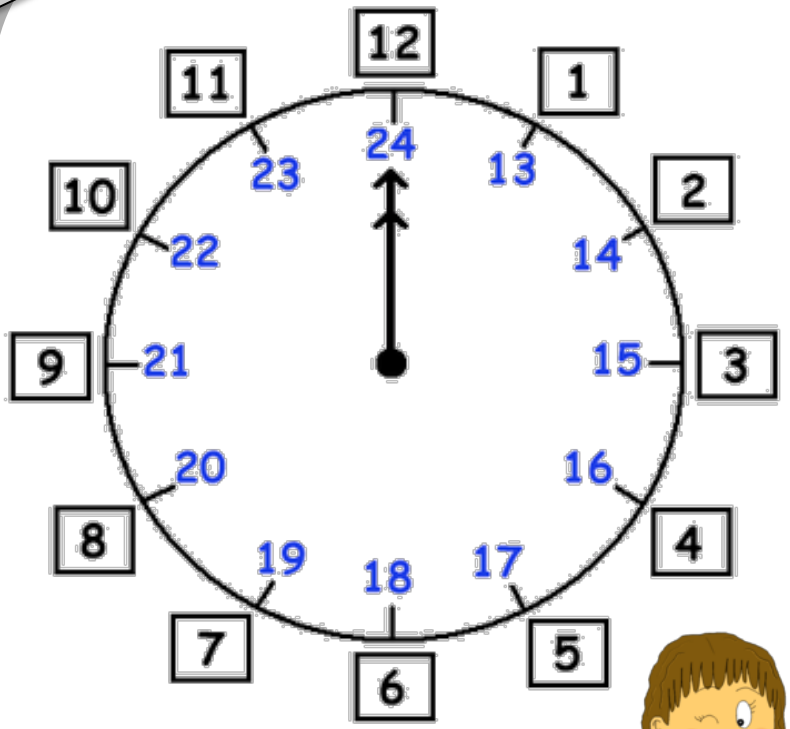

Les nombres écrits sur le cadran indiquent les heures.

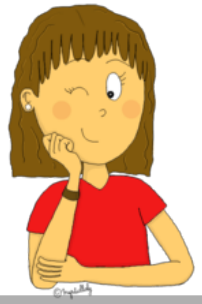

Pour donner l'heure de l'après-midi, j'ajoute 12.

+12

matin	Après-midi
1h	13h
2h	14h
…	
11h	23h
Midi (12h)	Minuit (00h)

Le cartable de Séverine

Mes.6 : Je sais lire l'heure

Retenir

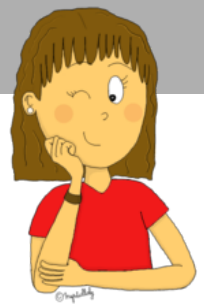

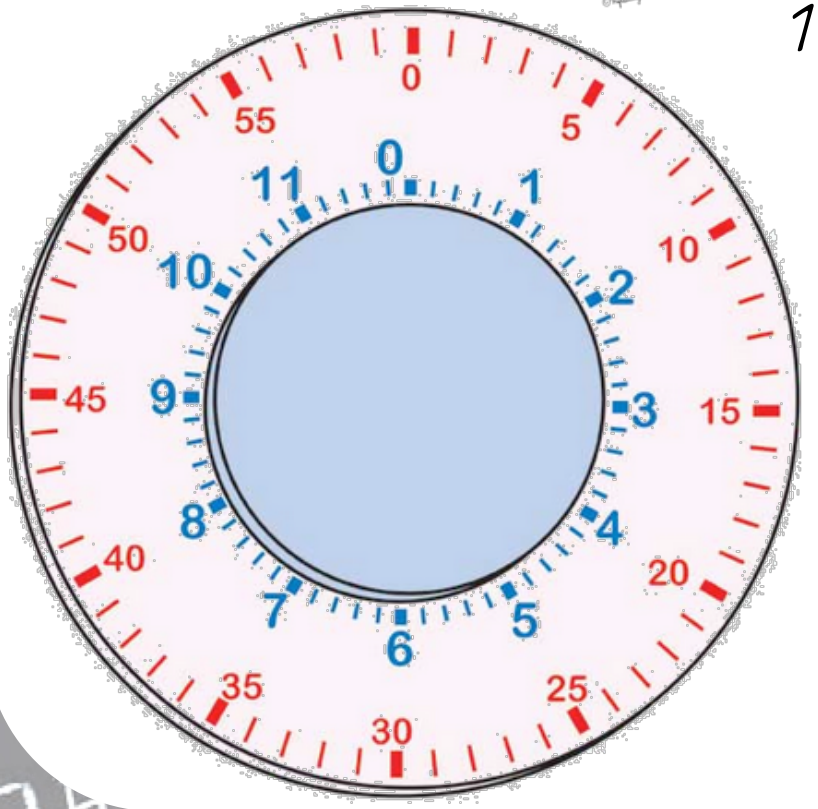

Les graduations autour du cadran indiquent les minutes.

1 graduation = 1 minute

Grande aiguille sur	minutes
12	0 min.
1	5 min.
2	10 min.
3	15 min.
4	20 min.
…	…
11	55 min.

Le cartable de Séverine

Mes.6 : Je sais lire l'heure

Retenir

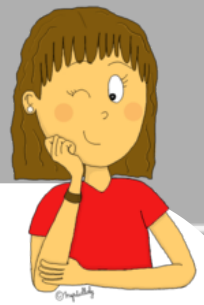

Quelle heure est-il?

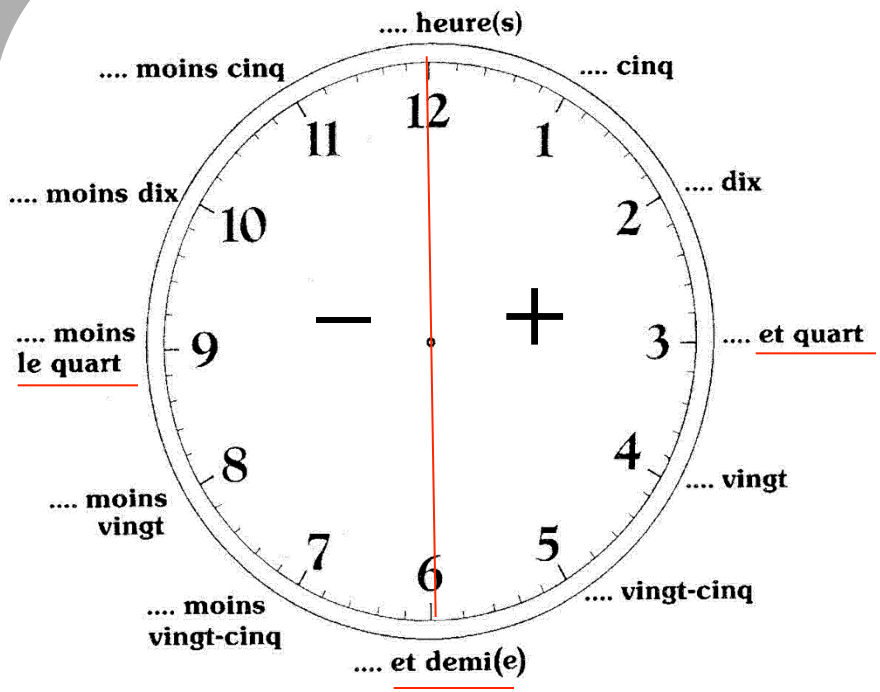

Les minutes :

*quart d'heure = 15 min.

--> ... h et quart

*demi-heure = 30 mn.

--> ... h et demi

*trois quarts d'heure = 45 min.

--> ... h moins le quart

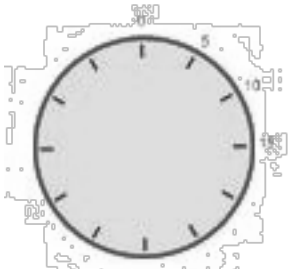

Une heure
ou 60 minutes

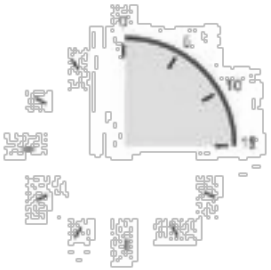

Un quart d'heure
ou 15 minutes

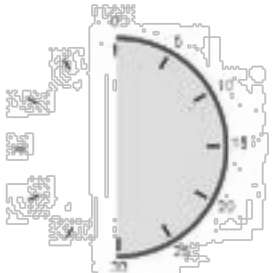

Un demi-heure
ou 30 minutes

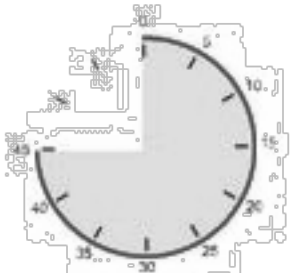

Trois quarts d'heure
ou 45 minutes

Le cartable de Séverine

S'exercer

Mes.6 : Je sais lire l'heure

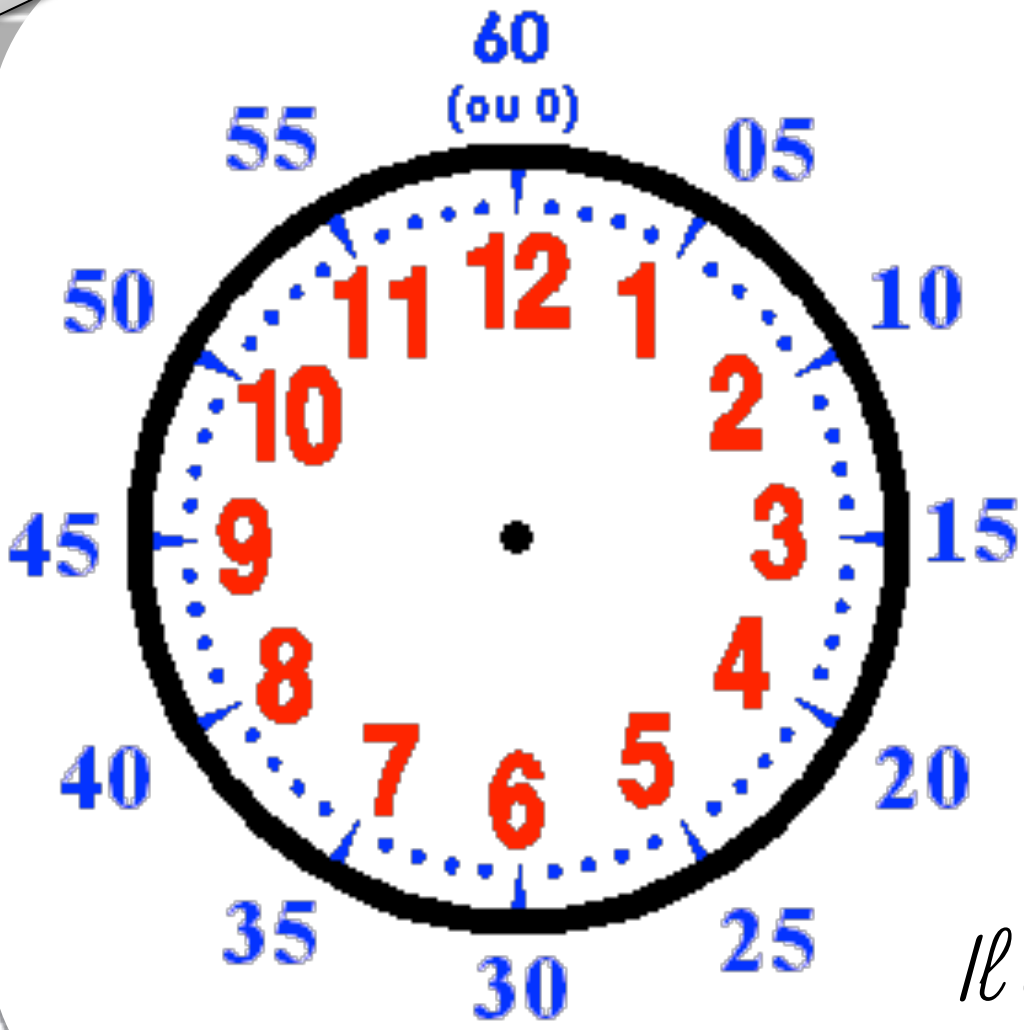

:

Il est ____ h _____

☺ 😐 ☹

Le cartable de Séverine

S'exercer

Mes.6 : Je sais lire l'heure

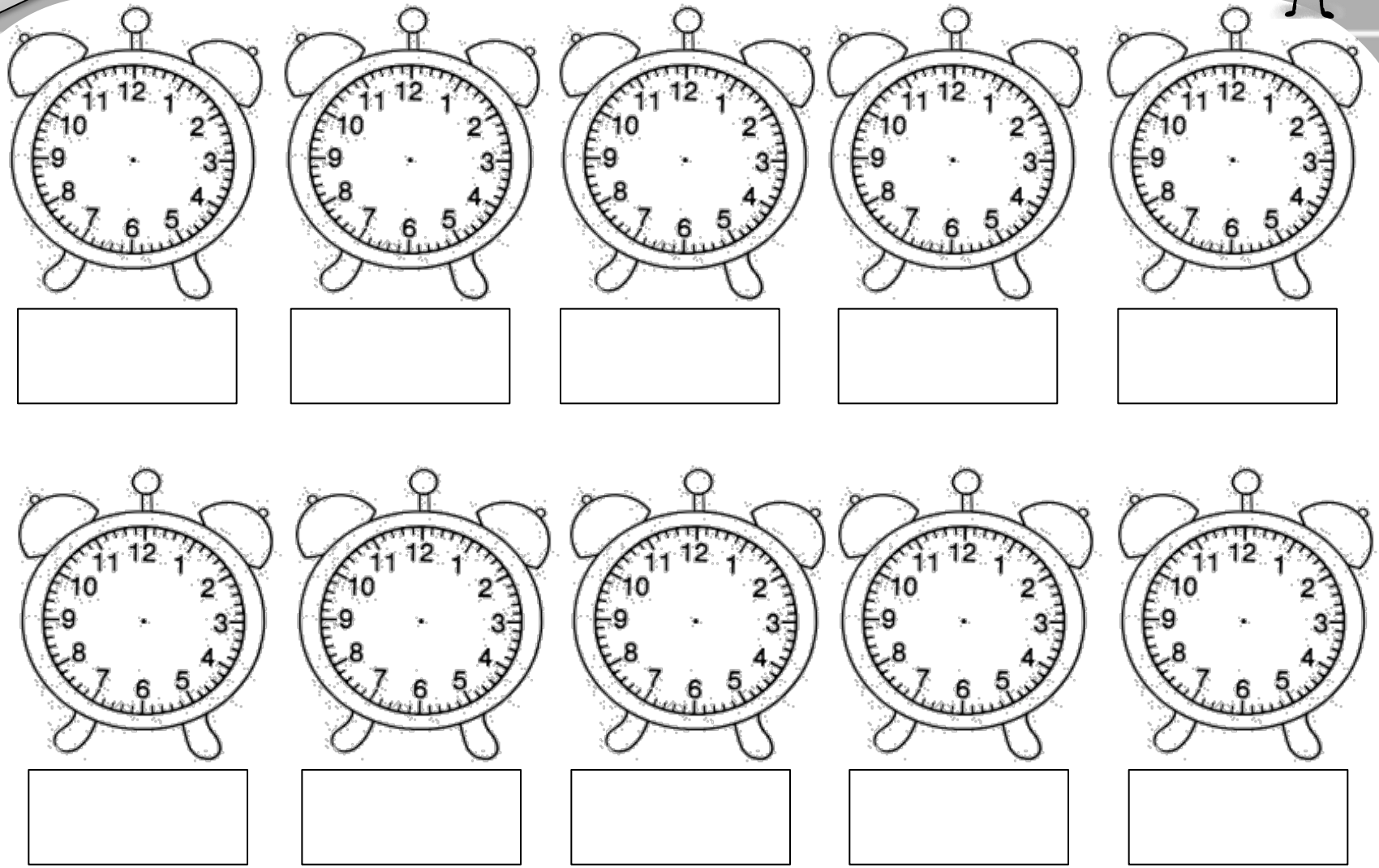

Le cartable de Séverine

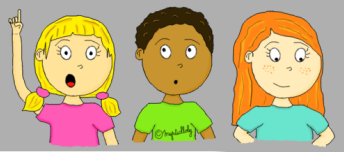

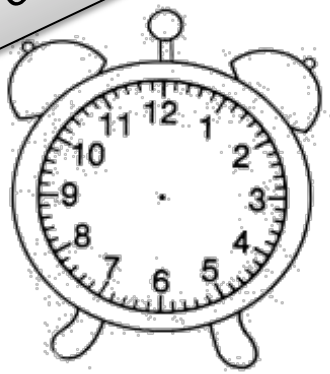

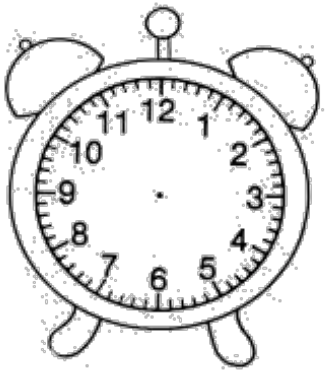

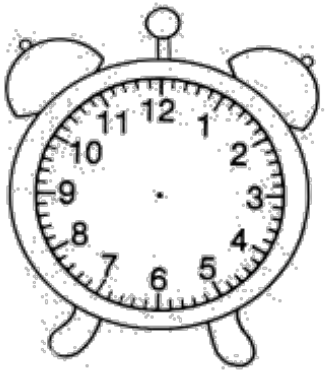

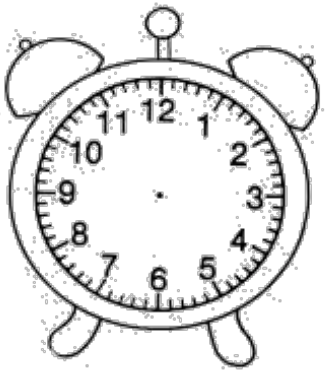

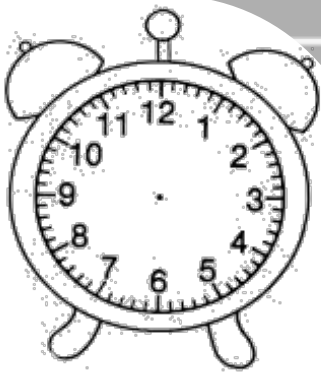

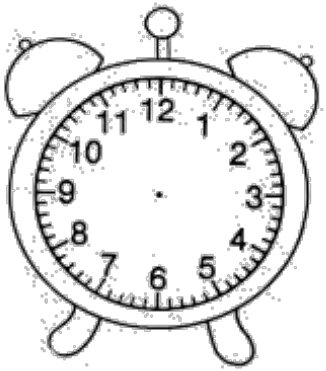

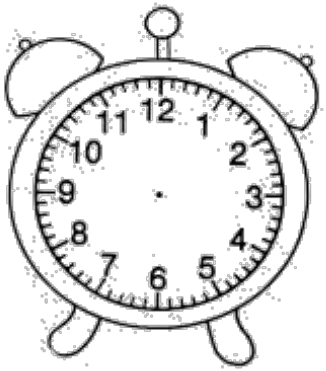

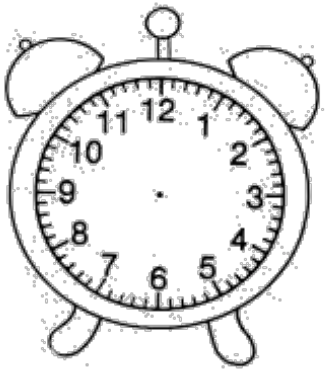

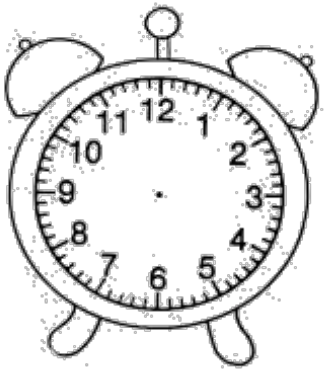

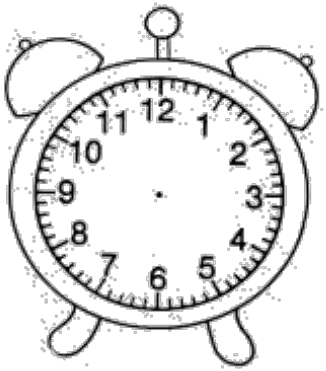

S'évaluer

Mes.6 : Je sais lire l'heure

..../ 10

Le cartable de Séverine