17 Dénombrer en utilisant le groupement par 10

✔ J'utilise le groupement par 10 pour dénombrer une grande collection.

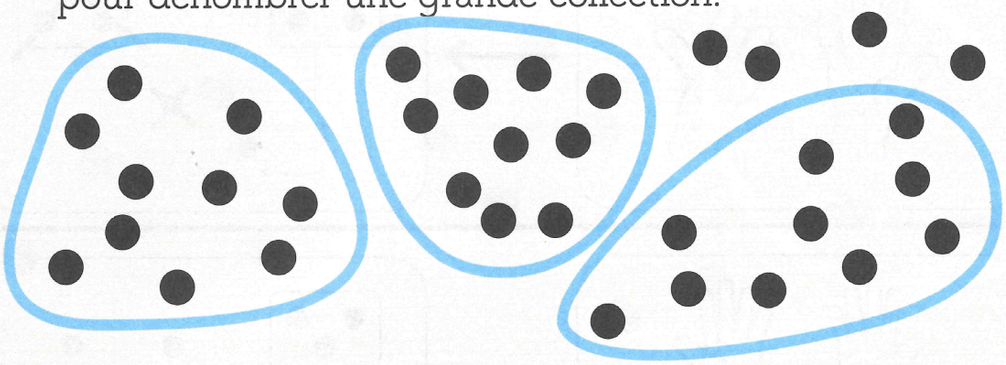

« Il y a trois paquets de 10 points et quatre points isolés. »

1 Dessine les cartes de 10 points et les points isolés.

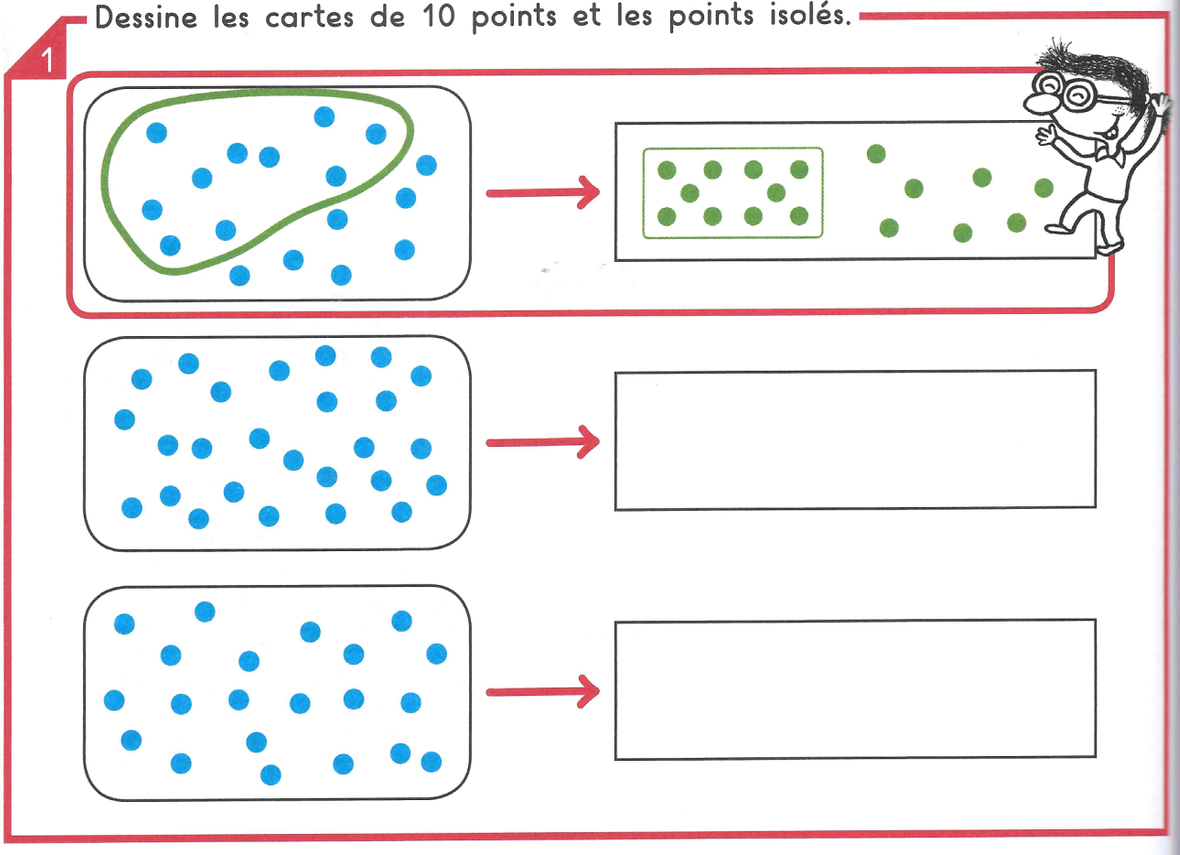

Complète à 6 avec des ronds verts et complète les égalités.

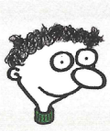

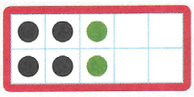

6 = 4 + 2.

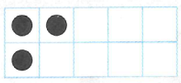

6 = 3 + ...

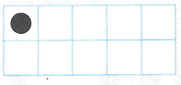

6 = 1 + ...

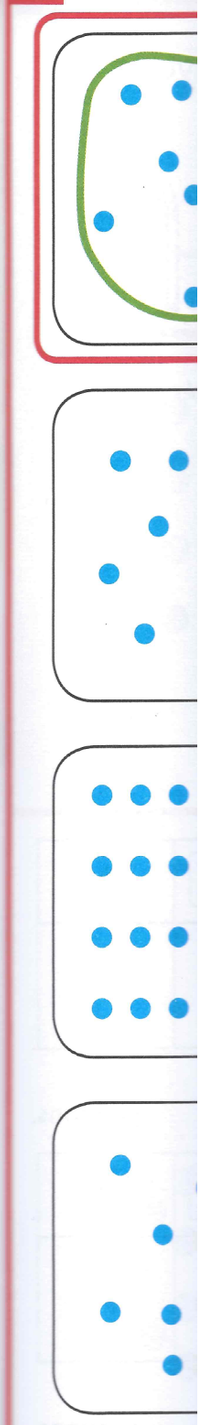

Barre l

2

6 =