Prénom : ..... Date : .....

Séance 69 Mesurons les longueurs en mètres et en centimètres

1 Estime chaque longueur puis mesure.

	Estimation		Mesure	
	Plus de 1 m	Moins de 1 m	Plus de 1 m	Moins de 1 m
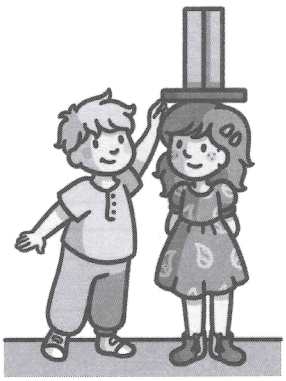 Ma taille	☐	☐	☐	☐
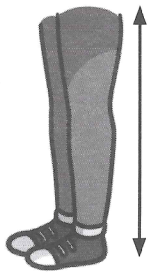 La longueur de ma jambe	☐	☐	☐	☐
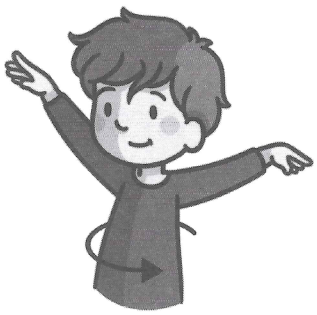 Mon tour de taille	☐	☐	☐	☐

© La Librairie des Écoles 2019

Prénom : ..... Date : .....

2 Mesure puis complète.

a)

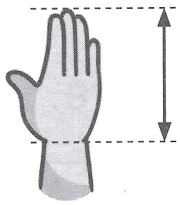

environ ☐ cm

b)

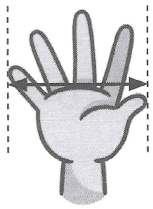

environ ☐ cm

c)

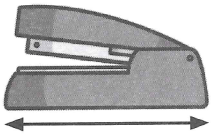

environ ☐ cm

d)

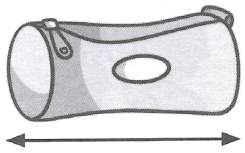

environ ☐ cm

3 Relie.

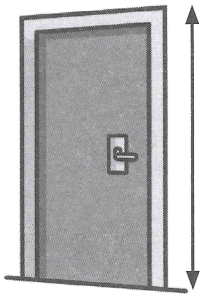

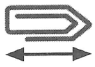

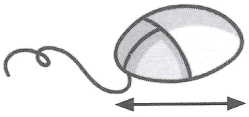

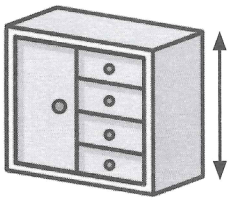

- environ 1 m
- environ 2 m
- environ 2 cm
- environ 10 cm

© La Librairie des Écoles 2019

Prénom : ..... Date : .....

Séance 70 Traçons des segments

1 Trace les segments.

a) Un segment plus court que ce segment.

b) Un segment plus long que ce segment.

c) Un segment aussi long que ce segment.

© La Librairie des Écoles 2019

Prénom : ..... Date : .....

2 Trace un segment qui mesure la moitié du segment déjà tracé.

a)

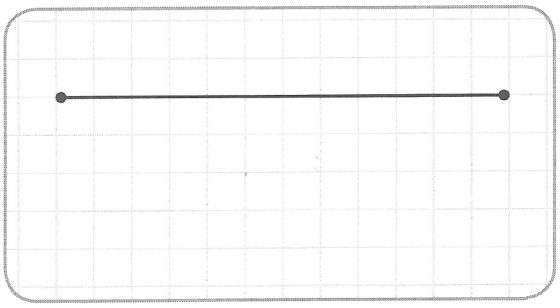

b)

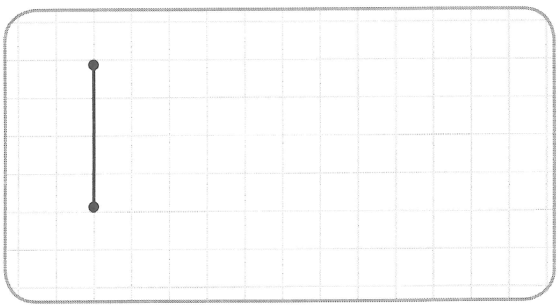

3 Trace un segment qui mesure le double du segment déjà tracé.

a)

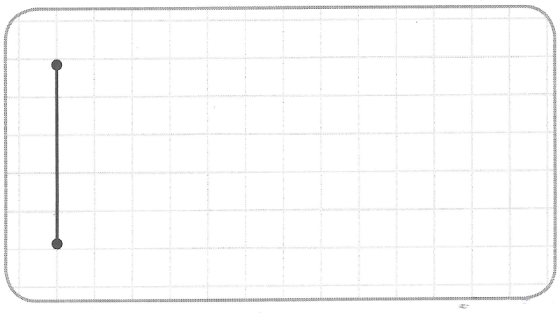

b)

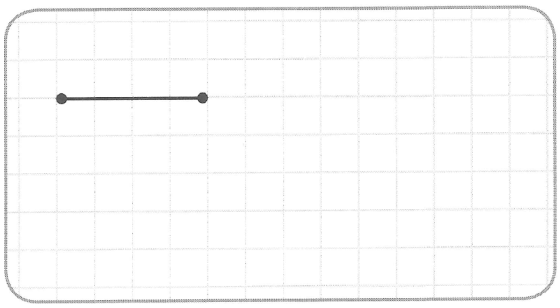

4 Trace un segment de longueur :

6 cm

9 cm

© La Librairie des Écoles 2019